Instructions:

This test uses diagrammatic information to assess your abstract reasoning ability. Each question consists of a series of diagrams that follow a logical sequence or contain a set of underlying rules. Your task is to choose the next diagram in the series.

After each question there are a number of different answer options. There is one, and only one, correct answer to each question. Select the answer that you think is correct.

Now there are some examples for you to practice. They are to help you understand what to do in the test.

1.

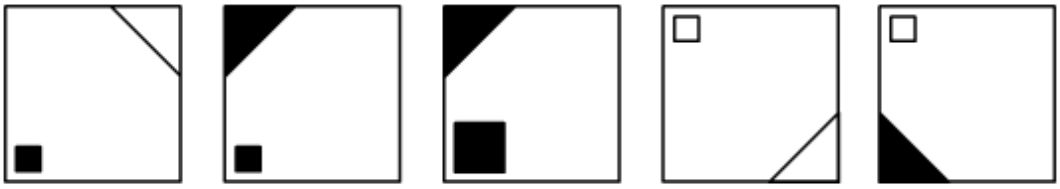

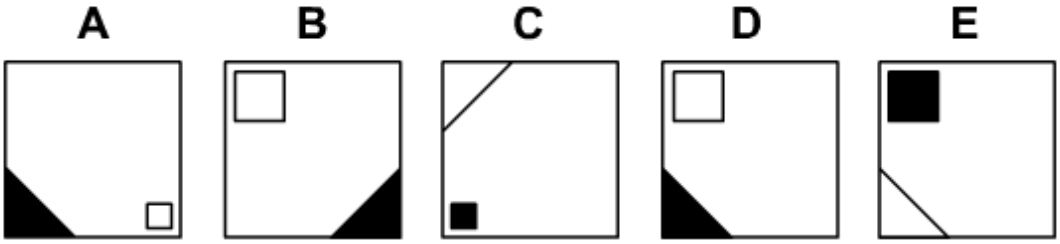

From the options available, please choose which diagram would come next in the series.

Correct answer: D

2.

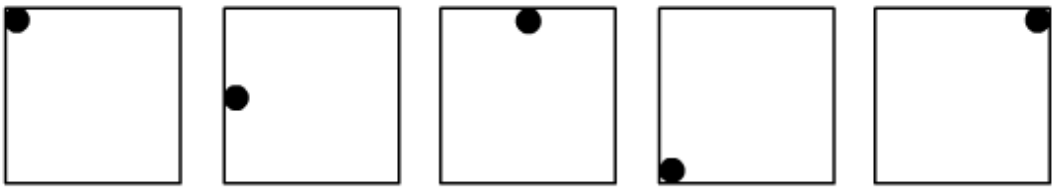

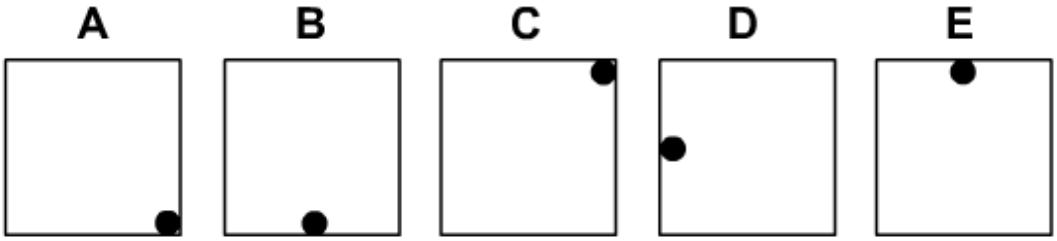

From the options available, please choose which diagram would come next in the series.

Correct answer: B

3.

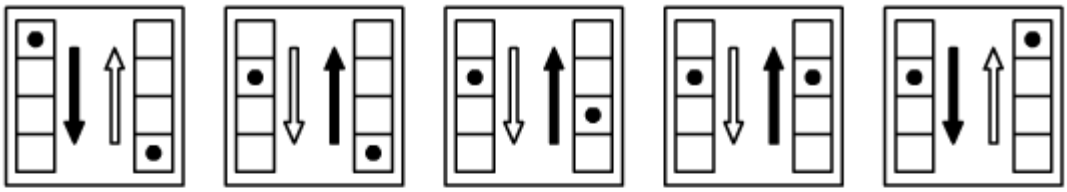

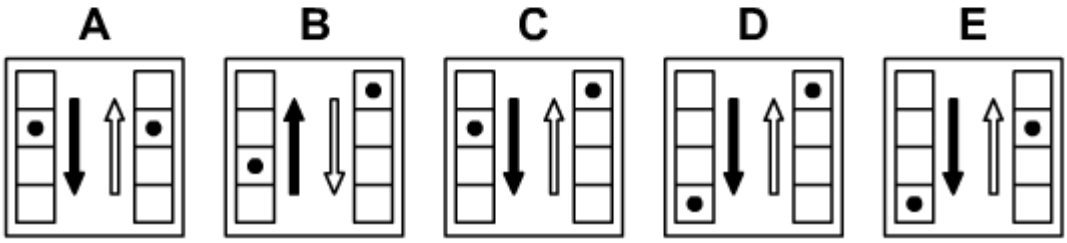

From the options available, please choose which diagram would come next in the series.

Correct answer: B